Chapter 5

School-Home Letter

Dear Family,

Throughout the next few weeks, our math class will be working with factors, multiples, and patterns. The students will study and learn to find factors and multiples and work with number patterns.

Here is a sample of how your child will be taught.

Vocabulary

common factor A number that is a factor of two or more numbers

common multiple A number that is a multiple of two or more numbers

divisible A number is divisible by another number if the quotient is a counting number and the remainder is zero.

composite number A whole number greater than 1 that has more than two factors

prime number A number that has exactly two factors: 1 and itself

MODEL Find Factor Pairs

Use division to find all the factor pairs for 36.
Divisibility rules can help.

Factors of 36	
$36 \div 1 = 36$	1, 36
$36 \div 2 = 18$	2, 18
$36 \div 3 = 12$	3, 12
$36 \div 6 = 6$	6, 6
$36 \div 9 = 4$	9, 4

Divisibility Rules
Every whole number is divisible by 1.
The number is even. It's divisible by 2.
The sum of the digits is divisible by 3.
The number is even, and divisible by 3.
The sum of the digits is divisible by 9.

Tips

Divisibility
A whole number is divisible by another whole number when the quotient is a whole number and the remainder is 0.

Activity

Using the divisibility rules, have your child find all the factor pairs for these numbers:
18, 48, 39, 63

© Houghton Mifflin Harcourt Publishing Company

Capítulo 5

Carta para la casa

Querida familia,

Durante las próximas semanas, en la clase de matemáticas trabajaremos con factores, múltiplos y patrones. Aprenderemos a hallar factores y múltiplos y a trabajar con patrones de números.

Este es un ejemplo de la manera como aprenderemos.

Vocabulario

factor común Un número que es factor de dos o más números

común múltiplo Un número que es múltiplo de dos o más números

divisible Un número es divisible entre otro número si el cociente es un número entero y el residuo es cero.

número compuesto Un número entero mayor que 1 que tiene más de dos factores

número primo Un número que tiene exactamente dos factores: 1 y él mismo

MODELO Hallar pares de factores

Usa la división para hallar todos los pares de factores para 36. Las reglas de divisibilidad te pueden ayudar.

Factores de 36	
$36 \div 1 = 36$	1, 36
$36 \div 2 = 18$	2, 18
$36 \div 3 = 12$	3, 12
$36 \div 6 = 6$	6, 6
$36 \div 9 = 4$	9, 4

Reglas de divisibilidad
Todos los números enteros son divisibles entre 1.
El número es par. Es divisible entre 2.
La suma de los dígitos es divisible entre 3.
El número es par y divisible entre 3.
La suma de los dígitos es divisible entre 9.

Pistas

Divisibilidad

Un número entero es divisible entre otro número entero si el cociente es un número entero y el residuo es 0.

Actividad

Usando las reglas de divisibilidad, pida a su niño o niña que halle todos los pares de factores para estos números: 18, 48, 39, 63.

© Houghton Mifflin Harcourt Publishing Company

Name _____

Model Factors

COMMON CORE STANDARD—4.OA.4
Gain familiarity with factors and multiples.

Use tiles to find all the factors of the product.
Record the arrays on grid paper and write the factors shown.

1. 15

$1 \times 15 = 15$
$3 \times 5 = 15$
1, 3, 5, 15

2. 30

_____
_____

3. 45

_____
_____

4. 19

_____
_____

5. 40

_____
_____
_____

6. 36

_____
_____
_____

7. 22

_____
_____
_____

8. 4

_____
_____
_____

9. 26

_____
_____

10. 49

_____
_____

11. 32

_____
_____

12. 23

_____
_____

Problem Solving Real World

13. Brooke has to set up 70 chairs in equal rows for the class talent show. But, there is not room for more than 20 rows. What are the possible number of rows that Brooke could set up?

_____

14. Eduardo thinks of a number between 1 and 20 that has exactly 5 factors. What number is he thinking of?

_____

© Houghton Mifflin Harcourt Publishing Company

Lesson Check (4.OA.4)

1. List all the factors of 24.

_____

_____

2. Natalia has 48 tiles. Write a factor pair for the number 48.

_____

_____

Spiral Review (4.OA.1, 4.NBT.5, 4.NBT.6)

3. The Pumpkin Patch is open every day. If it sells 2,750 pounds of pumpkins each day, about how many pounds does it sell in 7 days?

_____

_____

4.

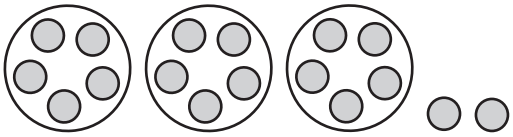

What is the remainder in the division problem modeled below?

_____

5.

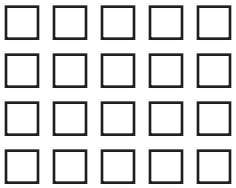

Represent the model shown below using a multiplication equation.

_____

_____

6. Channing jogs 10 miles a week. How many miles will she jog in 52 weeks?

_____

© Houghton Mifflin Harcourt Publishing Company

Name _____

Factors and Divisibility

COMMON CORE STANDARD—4.OA.4
Gain familiarity with factors and multiples.

Is 6 a factor of the number? Write *yes* or *no*.

1. 36

Think: $6 \times 6 = 36$

yes

2. 56 _____

3. 42 _____

4. 66 _____

Is 5 a factor of the number? Write *yes* or *no*.

5. 38 _____

6. 45 _____

7. 60 _____

8. 39 _____

List all the factor pairs in the table.

9.

Factors of 12	
_____ × _____ = _____	_____, _____
_____ × _____ = _____	_____, _____
_____ × _____ = _____	_____, _____

10.

Factors of 25	
_____ × _____ = _____	_____, _____
_____ × _____ = _____	_____, _____

11. List all the factor pairs for 48. Make a table to help.

_____

_____

Problem Solving Real World

12. Bryson buys a bag of 64 plastic miniature dinosaurs. Could he distribute them equally into six storage containers and not have any left over? **Explain**.

_____

13. Lori wants to distribute 35 peaches equally into baskets. She will use more than 1 but fewer than 10 baskets. How many baskets does Lori need?

_____

© Houghton Mifflin Harcourt Publishing Company

Lesson Check (4.OA.4)

1. Write three numbers greater than 20 that have 9 as a factor.

_____

_____

2. What digit(s) can be in the ones place of a number that has 5 as a factor?

_____

_____

Spiral Review (4.NBT.4, 4.NBT.5)

3. Write an expression that can be used to find 4×275 using mental math and properties of numbers.

_____

_____

4. Jack broke apart 5×216 as $(5 \times 200) + (5 \times 16)$ to multiply mentally. What strategy did Jack use?

_____

_____

5. Jordan has $55. She earns $67 by doing chores. How much money does Jordan have now?

_____

6. Trina has 72 collector's stamps. She puts 43 of the stamps into a stamp book. How many stamps are left?

_____

© Houghton Mifflin Harcourt Publishing Company

Name _____

Problem Solving • Common Factors

COMMON CORE STANDARD—4.OA.4
Gain familiarity with factors and multiples.

Solve each problem.

1. Grace is preparing grab bags for her store's open house. She has 24 candles, 16 pens, and 40 figurines. Each grab bag will have the same number of items, and all the items in a bag will be the same. How many items can Grace put in each bag?

Find the common factors of 24, 16, and 40.

1, 2, 4, or 8 items

2. Simon is making wreaths to sell. He has 60 bows, 36 silk roses, and 48 silk carnations. He wants to put the same number of items on each wreath. All the items on a wreath will be the same type. How many items can Simon put on each wreath?

_____

3. Justin has 20 pencils, 25 erasers, and 40 paper clips. He organizes them into groups with the same number of items in each group. All the items in a group will be the same type. How many items can he put in each group?

_____

4. A food bank has 50 cans of vegetables, 30 loaves of bread, and 100 bottles of water. The volunteers will put the items into boxes. Each box will have the same number of food items and all the items in the box will be the same type. How many items can they put in each box?

_____

5. A debate competition has participants from three different schools: 15 from James Elementary, 18 from George Washington School, and 12 from the MLK Jr. Academy. All teams must have the same number of students. Each team can have only students from the same school. How many students can be on each team?

_____

© Houghton Mifflin Harcourt Publishing Company

Lesson Check (4.OA.4)

1. What are all the common factors of 24, 64, and 88?

2. What are all the common factors of 15, 45, and 90?

Spiral Review (4.NBT.5, 4.NBT.6)

3. Dan puts $11 of his allowance in his savings account every week. How much money will he have after 15 weeks?

4. James is reading a book that is 1,400 pages. He will read the same number of pages each day. If he reads the book in 7 days, how many pages will he read each day?

5. Emma volunteered at an animal shelter for a total of 119 hours over 6 weeks. Estimate the number of hours she volunteered each week.

6. Write an expression that can be used to multiply 6×198 mentally.

© Houghton Mifflin Harcourt Publishing Company

Name _____

Factors and Multiples

COMMON CORE STANDARD—4.OA.4
Gain familiarity with factors and multiples.

Is the number a multiple of 8? Write *yes* or *no*.

1. 4

Think: Since $4 \times 2 = 8$, 4 is a *factor* of 8, not a multiple of 8.

no

2. 8 _____

3. 20 _____

4. 40 _____

List the next nine multiples of each number.
Find the common multiples.

5. Multiples of 4: 4, _____

Multiples of 7: 7, _____

Common multiples: _____

6. Multiples of 3: 3, _____

Multiples of 9: 9, _____

Common multiples: _____

7. Multiples of 6: 6, _____

Multiples of 8: 8, _____

Common multiples: _____

Tell whether 24 is a factor or multiple of the number.
Write *factor*, *multiple*, or *neither*.

8. 6 _____ **9.** 36 _____ **10.** 48 _____

Problem Solving Real World

11. Ken paid $12 for two magazines. The cost of each magazine was a multiple of $3. What are the possible prices of the magazines?

_____

12. Jodie bought some shirts for $6 each. Marge bought some shirts for $8 each. The girls spent the same amount of money on shirts. What is the least amount they could have spent?

_____

© Houghton Mifflin Harcourt Publishing Company

Lesson Check (4.OA.4)

1. Of the numbers listed below, which are NOT multiples of 4?

   2, 4, 7, 8, 12, 15, 19, 24, 34

   _____

2. What number is a common multiple of 5 and 9?

   _____

Spiral Review (4.OA.3, 4.NBT.2, 4.NBT.4, 4.NBT.5)

3. Jenny has 50 square tiles. She arranges the tiles into a rectangular array of 4 rows. How many tiles will be left over?

   _____

4. Jerome added two numbers. The sum was 83. One of the numbers was 45. What was the other number?

   _____

5. There are 18 rows of seats in the auditorium. There are 24 seats in each row. How many seats are in the auditorium?

   _____

6. The population of Riverdale is 6,735. What is the value of the 7 in the number 6,735?

   _____

© Houghton Mifflin Harcourt Publishing Company

Name _____

Prime and Composite Numbers

COMMON CORE STANDARD—4.OA.4
Gain familiarity with factors and multiples.

Tell whether the number is *prime* or *composite*.

1. 47

Think: Does 47 have other factors besides 1 and itself?

prime

2. 68

3. 52

4. 63

5. 75

6. 31

7. 77

8. 59

9. 87

10. 72

11. 49

12. 73

Problem Solving Real World

13. Kai wrote the number 85 on the board. Is 85 prime or composite? **Explain.**

14. Lisa says that 43 is a 2-digit odd number that is composite. Is she correct? **Explain.**

© Houghton Mifflin Harcourt Publishing Company

Lesson Check (4.OA.4)

1. Is the number 5 prime, composite, or neither?

_____

2. Is the number 1 prime, composite, or neither?

_____

Spiral Review (4.OA.3, 4.NBT.2, 4.NBT.3, 4.NBT.6)

3. A recipe for a vegetable dish contains a total of 924 calories. The dish serves 6 people. How many calories are in each serving?

_____

4. A store clerk has 45 shirts to pack in boxes. Each box holds 6 shirts. What is the fewest boxes the clerk will need to pack all the shirts?

_____

5. A total of 152,909 people visited a national park during one weekend. What is this number rounded to the nearest hundred thousand?

_____

_____

_____

6. What is the word form of the number 602,107?

_____

_____

_____

© Houghton Mifflin Harcourt Publishing Company

Name _____

Number Patterns

COMMON CORE STANDARD—4.OA.5
Generate and analyze patterns.

Use the rule to write the first twelve numbers in the pattern. Describe another pattern in the numbers.

1.

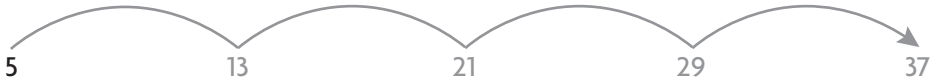

Rule: *Add 8.* First term: 5

Think: Add 8.

5, 13, 21, 29, 37, 45, 53, 61, 69, 77, 85, 93

All the terms are odd numbers.

2. Rule: *Subtract 7.* First term: 95

_____

_____

3. Rule: *Add 15, subtract 10.* First term: 4

_____

_____

4. Rule: *Add 1, multiply by 2.* First term: 2

_____

_____

Problem Solving Real World

5. Barb is making a bead necklace. She strings 1 white bead, then 3 blue beads, then 1 white bead, and so on. Write the numbers for the first eight beads that are white. What is the rule for the pattern?

_____

_____

6. An artist is arranging tiles in rows to decorate a wall. Each new row has 2 fewer tiles than the row below it. If the first row has 23 tiles, how many tiles will be in the seventh row?

_____

_____

© Houghton Mifflin Harcourt Publishing Company

Lesson Check (4.OA.5)

1. The rule for a pattern is *add 6*. The first term is 5. Write the first five terms in the pattern.

_____

2. What are the next two terms in the pattern 3, 6, 5, 10, 9, 18, 17, . . .?

_____

Spiral Review (4.OA.4, 4.NBT.4, 4.NBT.5)

3. To win a game, Roger needs to score 2,000 points. So far, he has scored 837 points. How many more points does Roger need to score?

_____

_____

4. Sue wants to use mental math to find 7×53. Write an expression she could use.

_____

_____

5. Pat listed all the numbers that have 15 as a multiple. Write the numbers in Pat's list.

_____

6. Complete the following sentence using the correct term.

14 is a _____ of 7 and 14.

_____

© Houghton Mifflin Harcourt Publishing Company