Chapter 1

School-Home Letter

Vocabulary

estimate A number close to an exact amount

compatible numbers Numbers that are easy to compute mentally and are close to the real numbers

Dear Family,

During the next few weeks, our math class will be learning to estimate and solve addition and subtraction problems using numbers through hundreds.

You can expect to see homework that provides practice with adding and subtracting numbers as well as estimating sums and differences.

Here is a sample of how your child will be taught to estimate sums.

MODEL Estimate Sums

These are two methods we will be using to estimate sums.

$367 + 512 = \blacksquare$

Use rounding.

STEP 1

Round each number to the nearest hundred.

$$\begin{array}{r} 367 \rightarrow 400 \\ \underline{+\ 512} \rightarrow 500 \end{array}$$

STEP 2

Add the rounded numbers.

$$\begin{array}{r} 400 \\ \underline{+\ 500} \\ 900 \end{array}$$

Use compatible numbers.

STEP 1

Find a compatible number for each addend.

$$\begin{array}{r} 105 \rightarrow 100 \\ \underline{+\ 362} \rightarrow 400 \end{array}$$

STEP 2

Add the numbers mentally.

$$\begin{array}{r} 100 \\ \underline{+\ 400} \\ 500 \end{array}$$

Tips

Choosing Compatible Numbers to Estimate Sums and Differences

A number may have more than one compatible number. For example, a compatible number for 362 could be 350 or 400. Whichever numbers are easiest to add or subtract mentally are the best ones to use for estimations.

Activity

Provide books with large numbers of pages (3-digit numbers). Have your child use rounding and compatible numbers to estimate the total number of pages in the two books and compare how many more pages one book has than the other.

© Houghton Mifflin Harcourt Publishing Company

Capítulo 1

Carta para la casa

Vocabulario

estimación Un número que se aproxima a una cantidad exacta

números compatibles Números con los que es fácil calcular mentalmente y que se aproximan a los números reales

Querida familia,

Durante las próximas semanas, en la clase de matemáticas aprenderemos a estimar y resolver problemas de suma y resta usando números hasta las centenas.

Llévare a la casa tareas con actividades para practicar la suma y la resta, y para estimar sumas y diferencias.

Este es un ejemplo de la manera como aprenderemos a estimar sumas.

MODELO Estimar sumas

Estos son dos métodos que usaremos para estimar sumas.

$367 + 512 = \blacksquare$

Usa el redondeo.

PASO 1

Redondea cada número a la centena más cercana.

$$\begin{array}{r} 367 \rightarrow 400 \\ \underline{+\ 512} \rightarrow 500 \end{array}$$

PASO 2

Suma los números que hallaste.

$$\begin{array}{r} 400 \\ \underline{+\ 500} \\ 900 \end{array}$$

Usa números compatibles.

PASO 1

Halla un número compatible para cada sumando.

$$\begin{array}{r} 105 \rightarrow 100 \\ \underline{+\ 362} \rightarrow 400 \end{array}$$

PASO 2

Suma los números mentalmente.

$$\begin{array}{r} 100 \\ \underline{+\ 400} \\ 500 \end{array}$$

Pistas

Elegir números compatibles para estimar sumas y restas

Un número puede tener más de un número compatible. Por ejemplo, un número compatible para 362 puede ser 350 o 400. Cualquiera de los números con el que sea más fácil sumar y restar mentalmente sirve para hacer estimaciones.

Actividad

Dé a su hijo o hija dos libros que tengan bastantes páginas (con números de 3 dígitos). Pídale que use el redondeo y los números compatibles para estimar el total de páginas de los dos libros y para averiguar cuántas más páginas tiene un libro que el otro.

© Houghton Mifflin Harcourt Publishing Company

Name _____

Number Patterns

COMMON CORE STANDARD—3.OA.9
Solve problems involving the four operations, and identify and explain patterns in arithmetic.

Find the sum. Then use the Commutative Property of Addition to write the related addition sentence.

1. 9 + 2 = 11
2 + 9 = 11

2. 4 + 7 = ____
____ + ____ = ____

3. 3 + 6 = ____
____ + ____ = ____

4. 3 + 10 = ____
____ + ____ = ____

5. 6 + 7 = ____
____ + ____ = ____

6. 7 + 5 = ____
____ + ____ = ____

7. 8 + 9 = ____
____ + ____ = ____

8. 0 + 4 = ____
____ + ____ = ____

9. 9 + 6 = ____
____ + ____ = ____

Is the sum even or odd? Write *even* or *odd*.

10. 5 + 2 _____

11. 6 + 4 _____

12. 1 + 0 _____

13. 5 + 5 _____

14. 3 + 8 _____

15. 7 + 7 _____

Problem Solving Real World

16. Ada writes 10 + 8 = 18 on the board. Maria wants to use the Commutative Property of Addition to rewrite Ada's addition sentence. What number sentence should Maria write?

_____
_____
_____

17. Jackson says he has an odd number of model cars. He has 6 cars on one shelf and 8 cars on another shelf. Is Jackson correct? **Explain**.

_____
_____
_____

© Houghton Mifflin Harcourt Publishing Company

Lesson Check (3.OA.9)

1. Marvella writes the addition problem $5 + 6$. Is this sum even or odd?

_____

2. What related number sentence shows the Commutative Property of Addition?

$$3 + 9 = 12$$

_____

Spiral Review (Reviews 2.MD.3, 2.MD.8, 2.MD.10)

3. Amber has 2 quarters, 1 dime, and 3 pennies. How much money does Amber have?

_____

_____

4. Josh estimates the height of his desk. What is a reasonable estimate?

_____

_____

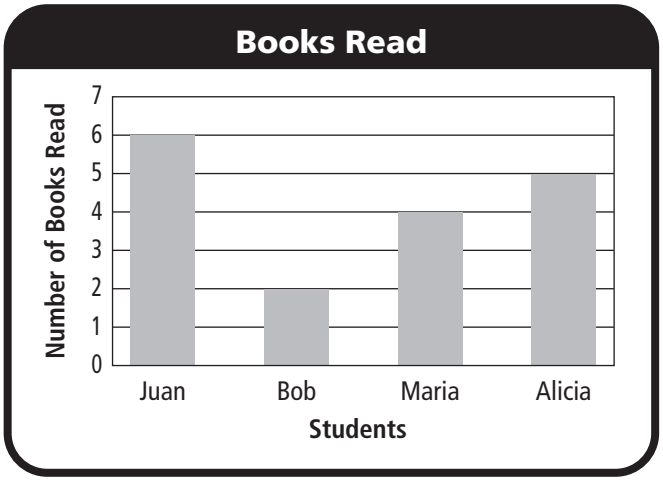

Use the bar graph for 5–6.

5. Who read the most books?

_____

6. Who read 3 more books than Bob?

_____

© Houghton Mifflin Harcourt Publishing Company

Name _____

Round to the Nearest Ten or Hundred

COMMON CORE STANDARD—3.NBT.1
Use place value understanding and properties of operations to perform multi-digit arithmetic.

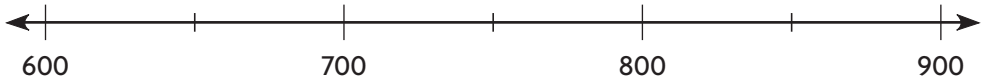

Locate and label 739 on the number line. Round to the nearest hundred.

1. 739 is between 700 and 800.

2. 739 is closer to _____ than it is to _____.

3. 739 rounded to the nearest hundred is _____.

Round to the nearest ten and hundred.

4. 363 _____ _____

5. 829 _____ _____

6. 572 _____ _____

7. 209 _____ _____

8. 663 _____ _____

9. 949 _____ _____

10. 762 _____ _____

11. 399 _____ _____

12. 402 _____ _____

Problem Solving Real World

13. The baby elephant weighs 435 pounds. What is its weight rounded to the nearest hundred pounds?

_____

14. Jayce sold 218 cups of lemonade at his lemonade stand. What is 218 rounded to the nearest ten?

_____

© Houghton Mifflin Harcourt Publishing Company

Lesson Check (3.NBT.1)

1. One day, 758 people visited the Monkey House at the zoo. What is 758 rounded to the nearest hundred?

_____

2. Sami ordered 132 dresses for her store. What is 132 rounded to the nearest ten?

_____

Spiral Review (Reviews 2.G.1, 2.G.3; 3.OA.9)

3. What property describes the number sentence?

$$6 + 0 = 6$$

_____

_____

4. Is the sum even or odd?

$$2 + 6$$

_____

_____

5.

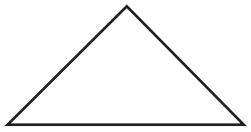

What name describes this shape?

_____

6.

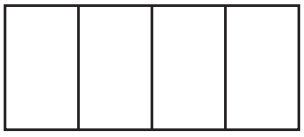

What word describes the equal shares of the shape?

_____

© Houghton Mifflin Harcourt Publishing Company

Name _____

Estimate Sums

COMMON CORE STANDARD—3.NBT.1
Use place value understanding and properties of operations to perform multi-digit arithmetic.

Use rounding or compatible numbers to estimate the sum.

1. 198 + 727 — 200 + 725 = 925
2. 87 + 34 — _____ + _____
3. 222 + 203 — _____ + _____
4. 52 + 39 — _____ + _____
5. 256 + 321 — _____ + _____
6. 302 + 412 — _____ + _____
7. 519 + 124 — _____ + _____
8. 790 + 112 — _____ + _____
9. 547 + 326 — _____ + _____
10. 325 + 458 — _____ + _____ = _____
11. 620 + 107 — _____ + _____ = _____

Problem Solving Real World

12. Stephanie read 72 pages on Sunday and 83 pages on Monday. About how many pages did Stephanie read during the two days?

_____

13. Matt biked 345 miles last month. This month he has biked 107 miles. Altogether, about how many miles has Matt biked last month and this month?

_____

© Houghton Mifflin Harcourt Publishing Company

Lesson Check (3.NBT.1)

1. The McBrides drove 317 miles on one day and 289 miles on the next day. Estimate the number of miles the McBrides drove during the two days.

_____

_____

2. Ryan counted 63 birds in his backyard last week. This week, he counted 71 birds in his backyard. About how many birds did Ryan count?

_____

_____

Spiral Review (Reviews 2.G.1; 3.NBT.1, 3.OA.9)

3.

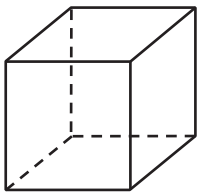

What name describes this shape?

_____

4. Is the sum even or odd?

$6 + 7$

_____

5. What is 503 rounded to the nearest hundred?

_____

6. What is 645 rounded to the nearest ten?

_____

© Houghton Mifflin Harcourt Publishing Company

Name _____

Mental Math Strategies for Addition

COMMON CORE STANDARD—3.NBT.2
Use place value understanding and properties of operations to perform multi-digit arithmetic.

Count by tens and ones to find the sum.
Use the number line to show your thinking.

1.

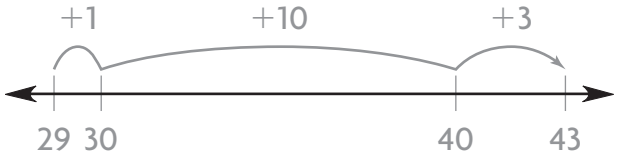

29 + 14 = 43

2. 36 + 28 = _____

3. 45 + 26 = _____

4. 52 + 34 = _____

Use mental math to find the sum.
Draw or describe the strategy you use.

5. 52 + 19 = _____

6. 122 + 306 = _____

Problem Solving Real World

7. Shelley spent 17 minutes washing the dishes. She spent 38 minutes cleaning her room. **Explain** how you can use mental math to find how long Shelley spent on the two tasks.

_____

_____

_____

_____

8. It took Marty 42 minutes to write a book report. Then he spent 18 minutes correcting his report. **Explain** how you can use mental math to find how long Marty spent on his book report.

_____

_____

_____

_____

© Houghton Mifflin Harcourt Publishing Company

Lesson Check (3.NBT.2)

1. Sylvia spent 36¢ for a pencil and 55¢ for a notepad. Use mental math to find how much she spent.

_____

2. Will spent 24 minutes putting together a model plane. Then he spent 48 minutes painting the model. How long did Will spend working on the model plane?

_____

Spiral Review (Reviews 2.G.1, 2.G.3; 3.OA.9, 3.NBT.1)

3.

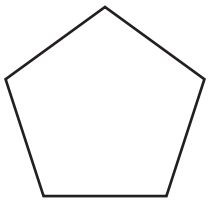

What name describes this shape?

_____

4.

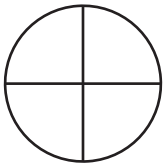

What word describes the equal shares of the shape?

_____

5. Tammy wrote the addition problem 5 + 6. Is this sum even or odd?

_____

_____

6. Greg counted 83 cars and 38 trucks in the mall parking lot. Estimate the total number of cars and trucks Greg counted.

_____

_____

© Houghton Mifflin Harcourt Publishing Company

Name _____

Use Properties to Add

COMMON CORE STANDARD—3.NBT.2
Use place value understanding and properties of operations to perform multi-digit arithmetic.

Use addition properties and strategies to find the sum.

1. 34 + 62 + 51 + 46 = 193

$$\begin{array}{r} 34 \\ 46 \\ 62 \\ +51 \\ \hline 193 \end{array}$$

10 10

2. 27 + 68 + 43 = _____

3. 42 + 36 + 18 = _____

4. 74 + 35 + 16 + 45 = _____

5. 41 + 26 + 149 = _____

6. 52 + 64 + 28 + 44 = _____

Problem Solving Real World

7. A pet shelter has 26 dogs, 37 cats, and 14 gerbils. How many of these animals are in the pet shelter in all?

_____

8. The pet shelter bought 85 pounds of dog food, 50 pounds of cat food, and 15 pounds of gerbil food. How many pounds of animal food did the pet shelter buy?

_____

© Houghton Mifflin Harcourt Publishing Company

Lesson Check (3.NBT.2)

1. At summer camp there are 52 boys, 47 girls, and 18 adults. How many people are at summer camp?

_____

2. At camp, 32 children are swimming, 25 are fishing, and 28 are canoeing. How many children are swimming, fishing, or canoeing?

_____

Spiral Review (Reviews 2.MD.3; 3.NBT.1)

3. Hank estimated the width of the door to his classroom in feet. What is a reasonable estimate?

_____

_____

4. Garth estimated the height of the door to his classroom in meters. What is a reasonable estimate?

_____

_____

5. Jeff's dog weighs 76 pounds. What is the dog's weight rounded to the nearest ten pounds?

_____

_____

6. Ms. Kirk drove 164 miles in the morning and 219 miles in the afternoon. Estimate the total number of miles she drove that day.

_____

_____

© Houghton Mifflin Harcourt Publishing Company

Name _____

Use the Break Apart Strategy to Add

COMMON CORE STANDARD—3.NBT.2
Use place value understanding and properties of operations to perform multi-digit arithmetic.

Estimate. Then use the break apart strategy to find the sum.

1. Estimate: 800

$$\begin{array}{r} 325 \\ +\ 494 \\ \hline \end{array} \begin{array}{l} = 300 + 20 + 5 \\ = 400 + 90 + 4 \\ \hline \quad 700 + 110 + 9 \end{array}$$

2. Estimate: _____

$$\begin{array}{r} 518 \\ +\ 372 \\ \hline \end{array} \begin{array}{l} = \\ = \end{array}$$

3. Estimate: _____

$$\begin{array}{r} 473 \\ +\ 123 \\ \hline \end{array} \begin{array}{l} = \\ = \end{array}$$

4. Estimate: _____

$$\begin{array}{r} 208 \\ +\ 569 \\ \hline \end{array} \begin{array}{l} = \\ = \end{array}$$

5. Estimate: _____

$$\begin{array}{r} 731 \\ +\ 207 \\ \hline \end{array} \begin{array}{l} = \\ = \end{array}$$

6. Estimate: _____

$$\begin{array}{r} 495 \\ +\ 254 \\ \hline \end{array} \begin{array}{l} = \\ = \end{array}$$

Problem Solving Real World

Use the table for 7–8.

7. Laura is making a building using Set A and Set C. How many blocks can she use in her building?

_____

8. Clark is making a building using Set B and Set C. How many blocks can he use in his building?

_____

Build-It Blocks	
Set	**Number of Blocks**
A	165
B	188
C	245

© Houghton Mifflin Harcourt Publishing Company

Lesson Check (3.NBT.2)

1. Arthur read two books last week. One book has 216 pages. The other book has 327 pages. Altogether, how many pages are in the two books?

_____

2. One skeleton in a museum has 189 bones. Another skeleton has 232 bones. How many bones are in the two skeletons?

_____

Spiral Review (Reviews 2.MD.8, 3.OA.9, 3.NBT.2)

3. Culver has 1 quarter, 3 dimes, and 1 penny. How much money does he have?

_____

4. Felicia has 34 quarters, 25 dimes, and 36 pennies. How many coins does Felicia have?

_____

5. Jonas wrote $9 + 8 = 17$. What number sentence shows the Commutative Property of Addition?

_____

6. At Kennedy School there are 37 girls and 36 boys in the third grade. How many students are in the third grade at Kennedy School?

_____

© Houghton Mifflin Harcourt Publishing Company

Name _____

Use Place Value to Add

COMMON CORE STANDARD—3.NBT.2
Use place value understanding and properties of operations to perform multi-digit arithmetic.

Estimate. Then find the sum.

1. Estimate: 600

$$\begin{array}{r} {}^{1}\,324 \\ +\ 285 \\ \hline 609 \end{array}$$

2. Estimate: _____

$$\begin{array}{r} 519 \\ +\ 347 \\ \hline \end{array}$$

3. Estimate: _____

$$\begin{array}{r} 323 \\ +\ 151 \\ \hline \end{array}$$

4. Estimate: _____

$$\begin{array}{r} 169 \\ +\ 354 \\ \hline \end{array}$$

5. Estimate: _____

$$\begin{array}{r} 148 \\ +\ 285 \\ \hline \end{array}$$

6. Estimate: _____

$$\begin{array}{r} 270 \\ +\ 453 \\ \hline \end{array}$$

7. Estimate: _____

$$\begin{array}{r} 275 \\ +\ 116 \\ \hline \end{array}$$

8. Estimate: _____

$$\begin{array}{r} 157 \\ +\ 141 \\ \hline \end{array}$$

9. Estimate: _____

$$\begin{array}{r} 127 \\ +\ 290 \\ \hline \end{array}$$

10. Estimate: _____

$$\begin{array}{r} 258 \\ +\ 565 \\ \hline \end{array}$$

11. Estimate: _____

$$\begin{array}{r} 311 \\ +\ 298 \\ \hline \end{array}$$

12. Estimate: _____

$$\begin{array}{r} 534 \\ +\ 256 \\ \hline \end{array}$$

Problem Solving Real World

13. Mark has 215 baseball cards. Emily has 454 baseball cards. How many baseball cards do Mark and Emily have altogether?

_____

14. Jason has 330 pennies. Richie has 268 pennies. Rachel has 381 pennies. Which two students have more than 700 pennies combined?

_____

© Houghton Mifflin Harcourt Publishing Company

Lesson Check (3.NBT.2)

1. There are 167 students in the third grade. The same number of students is in the fourth grade. How many third graders and fourth graders are there?

_____

2. Jamal read a book with 128 pages. Then he read a book with 179 pages. How many pages did Jamal read?

_____

Spiral Review (3.NBT.1, 3.NBT.2)

3. Adam travels 248 miles on Monday. He travels 167 miles on Tuesday. Estimate the total number of miles Adam travels.

_____

_____

4. Wes made $14, $62, $40, and $36 mowing lawns. How much did he make mowing lawns?

_____

_____

5. There are 24 students in Mrs. Cole's class and 19 students in Mr. Garmen's class. How many students are in the two classes?

_____

6. There were 475 children at the baseball game on Sunday. What is 475 rounded to the nearest ten?

_____

© Houghton Mifflin Harcourt Publishing Company

Name _____

Estimate Differences

COMMON CORE STANDARD—3.NBT.1
Use place value understanding and properties of operations to perform multi-digit arithmetic.

Use rounding or compatible numbers to estimate the difference.

1. 40 − 13 — 40 − 10 = 30
2. 762 − 332 — ____ − ____
3. 823 − 242 — ____ − ____
4. 98 − 49 — ____ − ____
5. 287 − 162 — ____ − ____
6. 359 − 224 — ____ − ____
7. 68 − 31 — ____ − ____
8. 476 − 155 — ____ − ____
9. 622 − 307 — ____ − ____
10. 771 − 531
    ____ − ____ = ____
11. 299 − 61
    ____ − ____ = ____

Problem Solving Real World

12. Ben has a collection of 812 stamps. He gives his brother 345 stamps. About how many stamps does Ben have left?

_____

_____

13. Savannah's bakery sold 284 loaves of bread in September. In October the bakery sold 89 loaves. About how many more loaves of bread did Savannah's bakery sell in September than in October?

_____

_____

© Houghton Mifflin Harcourt Publishing Company

Lesson Check (3.NBT.1)

1. Jorge has 708 baseball cards and 394 basketball cards. About how many more baseball cards than basketball cards does Jorge have?

_____

_____

2. Danika is making necklaces. She has 512 silver beads and 278 blue beads. About how many more silver than blue beads does Danika have?

_____

_____

Spiral Review (3.NBT.1, 3.NBT.2)

3. A store manager ordered 402 baseball caps and 122 ski caps. Estimate the total number of caps the manager ordered.

_____

_____

4. Autumn collected 129 seashells at the beach. What is 129 rounded to the nearest ten?

_____

_____

5. Find the sum.

$$\begin{array}{r} 585 \\ +\ 346 \\ \hline \end{array}$$

6. Julie made $22, $55, $38, and $25 babysitting. How much did she make babysitting?

_____

© Houghton Mifflin Harcourt Publishing Company

Name _____

Mental Math Strategies for Subtraction

COMMON CORE STANDARD—3.NBT.2
Use place value understanding and properties of operations to perform multi-digit arithmetic.

Use mental math to find the difference. Draw or describe the strategy you use.

1.

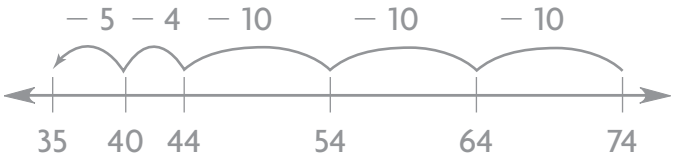

$74 - 39 =$ 35

2. $93 - 28 =$ _____

3. $51 - 9 =$ _____

4. $76 - 23 =$ _____

5. $357 - 214 =$ _____

6. $285 - 99 =$ _____

Problem Solving Real World

7. Ruby has 78 books. Thirty-one of the books are on shelves. The rest are still packed in boxes. How many of Ruby's books are still in boxes?

_____

8. Kyle has 130 pins in his collection. He has 76 of the pins displayed on his wall. The rest are in a drawer. How many of Kyle's pins are in a drawer?

_____

© Houghton Mifflin Harcourt Publishing Company

Lesson Check (3.NBT.2)

1. One day, a baker made 54 fruit pies. At the end of the day, only 9 of the pies were NOT sold. How many pies were sold that day?

_____

2. George's father bought a 50-pound bag of wild bird seed. At the end of two weeks, 36 pounds of seed were left in the bag. How many pounds of seed had been used?

_____

Spiral Review (3.NBT.1, 3.NBT.2)

3. For a party, Shaun blew up 36 red balloons, 28 white balloons, and 24 blue balloons. How many total balloons did he blow up?

_____

4. Tiffany has read 115 pages of her book. She has 152 pages left to read. How many pages are in the book?

_____

5. The flower shop had 568 flowers on Monday. By Tuesday, the shop had 159 flowers left. About how many flowers had been sold?

_____

_____

6. There are 383 books in one section of the school library. Of the books, 165 are fiction books. Estimate the number of books in that section that are NOT fiction.

_____

_____

© Houghton Mifflin Harcourt Publishing Company

Name _____

Use Place Value to Subtract

COMMON CORE STANDARD—3.NBT.2
Use place value understanding and properties of operations to perform multi-digit arithmetic.

Estimate. Then find the difference.

1. Estimate: 500

7 15
~~5~~8~~5~~
− 119

2. Estimate: _____

738
− 227

3. Estimate: _____

651
− 376

4. Estimate: _____

815
− 281

5. Estimate: _____

487
− 290

6. Estimate: _____

936
− 329

7. Estimate: _____

270
− 128

8. Estimate: _____

364
− 177

9. Estimate: _____

627
− 253

10. Estimate: _____

862
− 419

11. Estimate: _____

726
− 148

12. Estimate: _____

543
− 358

Problem Solving Real World

13. Mrs. Cohen has 427 buttons. She uses 195 buttons to make puppets. How many buttons does Mrs. Cohen have left?

_____

14. There were 625 ears of corn and 247 tomatoes sold at a farm stand. How many more ears of corn were sold than tomatoes?

_____

© Houghton Mifflin Harcourt Publishing Company

Lesson Check (3.NBT.2)

1. On Saturday, 453 people go to a school play. On Sunday, 294 people go to the play. How many more people go to the play on Saturday?

_____

2. Corey has 510 marbles. He fills one jar with 165 marbles. How many of Corey's marbles are NOT in the jar?

_____

Spiral Review (3.NBT.1, 3.NBT.2)

3. Pattie brought 64 peppers to sell at the farmers' market. There were 12 peppers left at the end of the day. How many peppers did Pattie sell?

_____

_____

4. An airplane flies 617 miles in the morning. Then it flies 385 miles in the afternoon. About how many more miles does the airplane fly in the morning?

_____

_____

5. What is the unknown number?

$(\blacksquare + 4) + 59 = 70$

_____

6. Dexter has 128 shells. He needs 283 more shells for his art project. How many shells will Dexter use for his art project?

_____

© Houghton Mifflin Harcourt Publishing Company

Name _____

Combine Place Values to Subtract

COMMON CORE STANDARD—3.NBT.2
Use place value understanding and properties of operations to perform multi-digit arithmetic.

Estimate. Then find the difference.

1. Estimate: 200

476
− 269

2. Estimate: _____

615
− 342

3. Estimate: _____

508
− 113

4. Estimate: _____

716
− 229

5. Estimate: _____

700
− 326

6. Estimate: _____

325
− 179

7. Estimate: _____

935
− 813

8. Estimate: _____

358
− 292

9. Estimate: _____

826
− 617

10. Estimate: _____

900
− 158

11. Estimate: _____

607
− 568

12. Estimate: _____

973
− 869

Problem Solving Real World

13. Bev scored 540 points. This was 158 points more than Ike scored. How many points did Ike score?

_____

14. A youth group earned $285 washing cars. The group's expenses were $79. How much profit did the group make washing cars?

_____

© Houghton Mifflin Harcourt Publishing Company

Lesson Check (3.NBT.2)

1. A television program lasts for 120 minutes. Of that time, 36 minutes are taken up by commercials. What is the length of the actual program without the commercials?

_____

2. Syd spent 215 minutes at the library. Of that time, he spent 120 minutes on the computer. How much of his time at the library did Sid NOT spend on the computer?

_____

Spiral Review (3.NBT.1, 3.NBT.2)

3. Xavier's older brother has 568 songs on his music player. To the nearest hundred, about how many songs are on the music player?

_____

4. The students traveled to the zoo in 3 buses. One bus had 47 students. The second bus had 38 students. The third bus had 43 students. How many total students were on the three buses?

_____

5. Callie has 83 postcards in her collection. Of the postcards, 24 are from Canada. The rest of the postcards are from the United States. How many of the postcards are from the United States?

_____

6. There were 475 seats set up for the school play. At one performance, 189 of the seats were empty. How many seats were filled at that performance?

_____

© Houghton Mifflin Harcourt Publishing Company

Name _____

Problem Solving • Model Addition and Subtraction

COMMON CORE STANDARD—3.OA.8
Solve problems involving the four operations, and identify and explain patterns in arithmetic.

Use the bar model to solve the problem.

1.

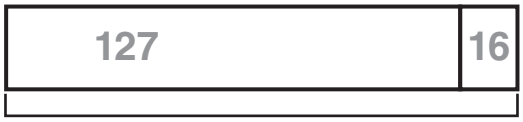

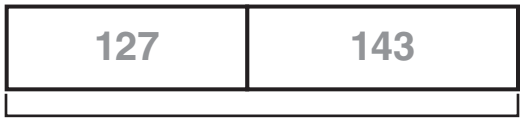

Elena went bowling. Elena's score in the first game was 127. She scored 16 more points in the second game than in the first game. What was her total score?

▲ points

127 + 16 = ▲

143 = ▲

■ points

127 + 143 = ■

270 = ■

270 points

2.

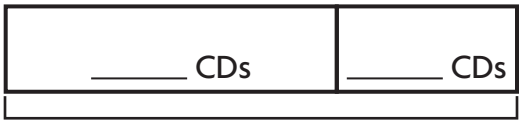

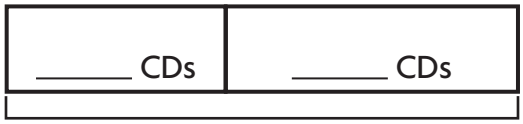

Mike's Music sold 287 CDs on the first day of a 2-day sale. The store sold 96 more CDs on the second day than on the first day. How many CDs in all were sold during the 2-day sale?

★ CDs

★ =

♦ CDs

♦ =

_____

© Houghton Mifflin Harcourt Publishing Company

Lesson Check (3.OA.8)

1. Ms. Hinely picked 46 tomatoes from her garden on Friday. On Saturday, she picked 17 tomatoes. How many tomatoes did she pick?

_____

2. Rosa read 57 pages of a book in the morning. She read 13 fewer pages in the afternoon. How many pages did Rosa read in the afternoon?

_____

Spiral Review (3.NBT.1, 3.NBT.2)

3. Mike has 57 action figures. Alex has 186 action figures. Estimate the number of action figures Mike and Alex have altogether.

_____

_____

_____

4. There are 500 sheets of paper in the pack Hannah bought. She has used 137 sheets already. How many sheets of paper does Hannah have left?

_____

_____

_____

5. There were 378 visitors to the science museum on Friday. There were 409 visitors on Saturday. How many more people visited the museum on Saturday?

_____

6. Ravi scores 247 points in a video game. How many more points does he need to score a total of 650?

_____

© Houghton Mifflin Harcourt Publishing Company